Name: **Class:**

time

Show the time for each clock.

1. 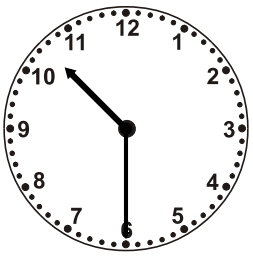

2. 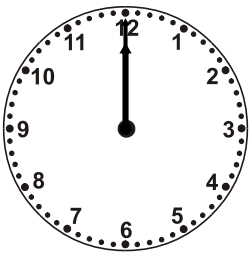

3. 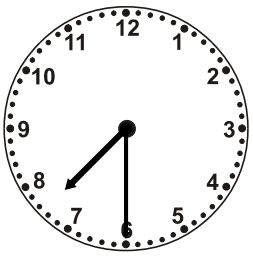

4. 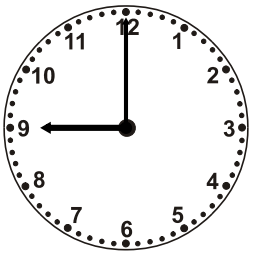

5. 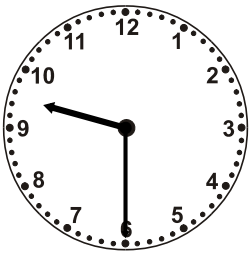

6. 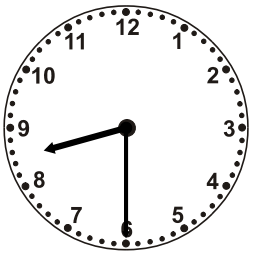

7. 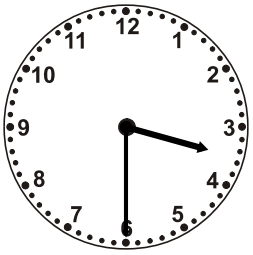

8. 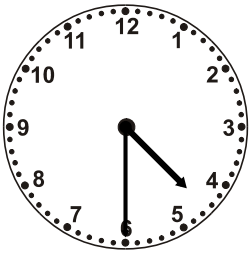

9. 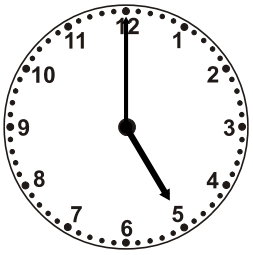

10. 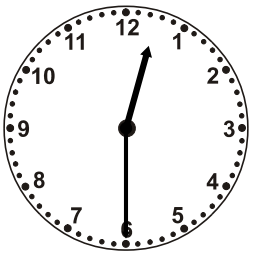

11. 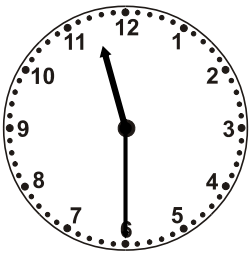

12. 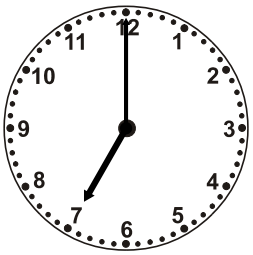

Answers

time

Show the time for each clock.

1. 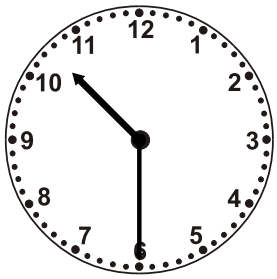

10:30

2. 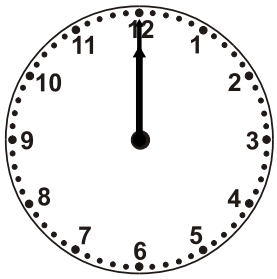

12:00

3. 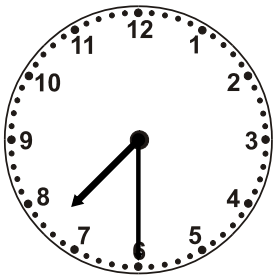

7:30

4. 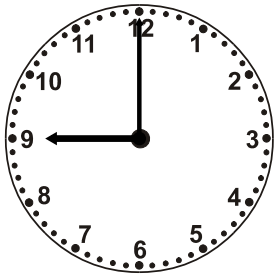

9:00

5. 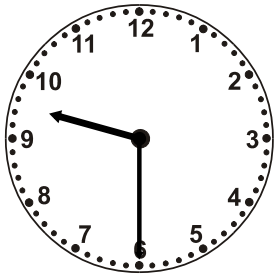

9:30

6. 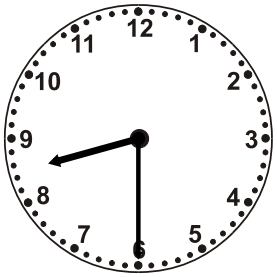

8:30

7. 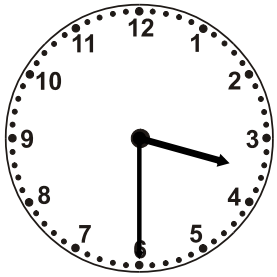

3:30

8. 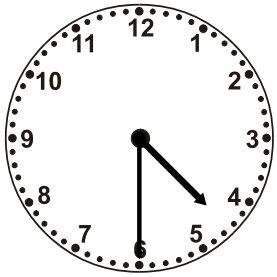

4:30

9. 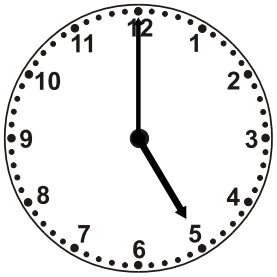

5:00

10. 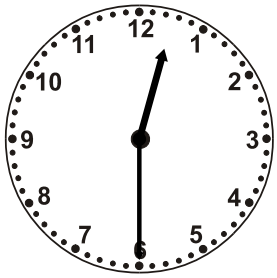

12:30

11. 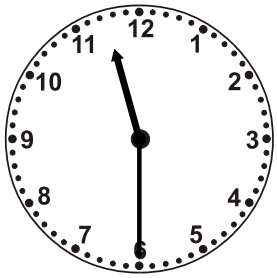

11:30

12. 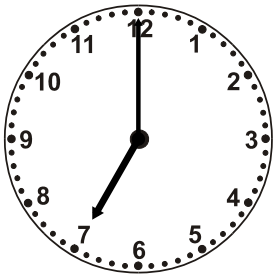

7:00