Name:

Class:

time

Show the time for each clock.

1.
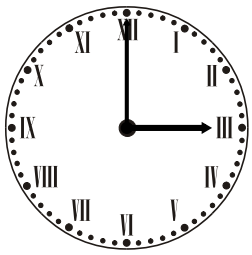

2.
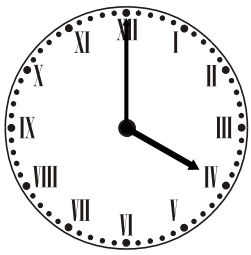

3.
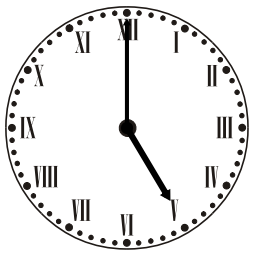

4.
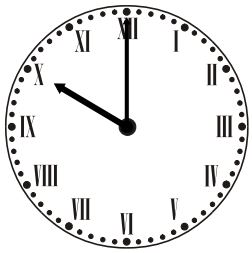

5.
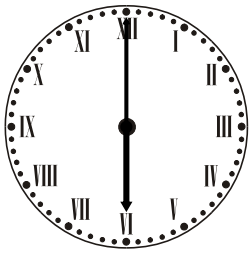

6.
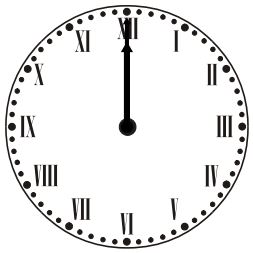

7.
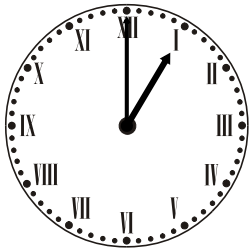

8.
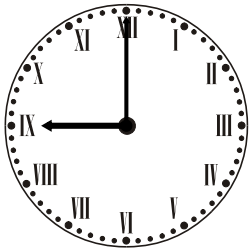

9.
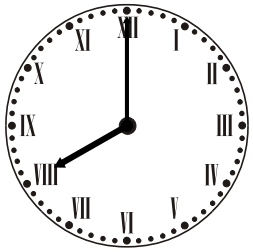

10.
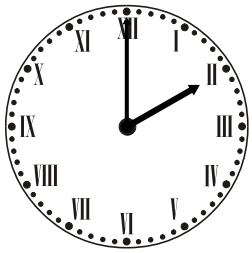

11.
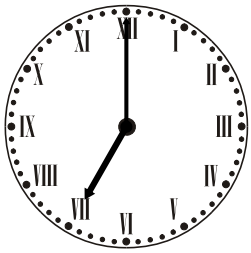

12.
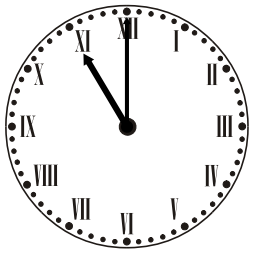

Answers

time

Show the time for each clock.

1. 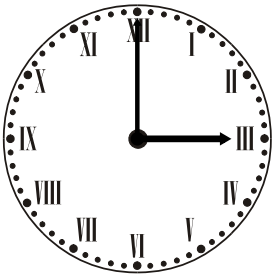

3:00

2. 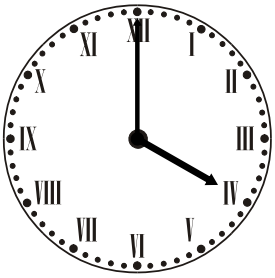

4:00

3. 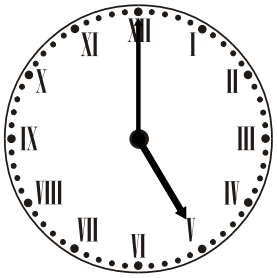

5:00

4. 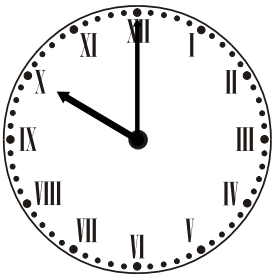

10:00

5. 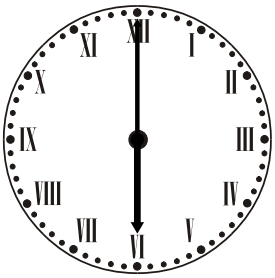

6:00

6. 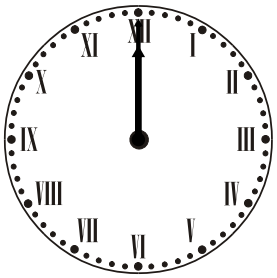

12:00

7. 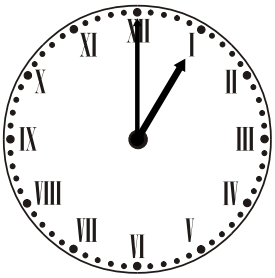

1:00

8. 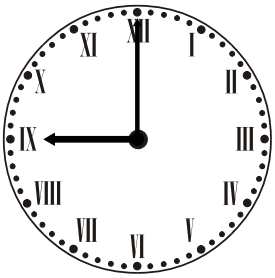

9:00

9. 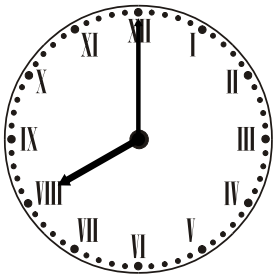

8:00

10. 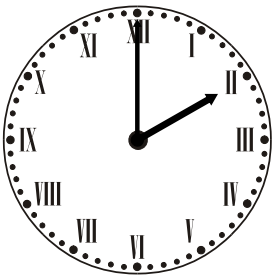

2:00

11. 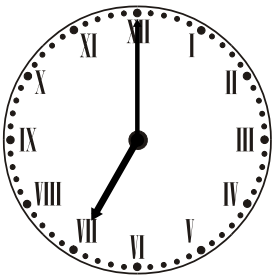

7:00

12. 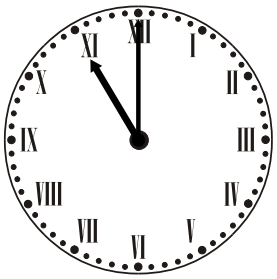

11:00