Name:

Class:

time

Show the time for each clock.

1.
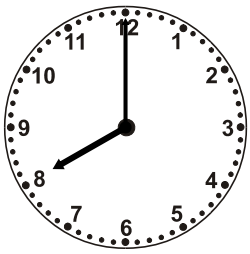

2.
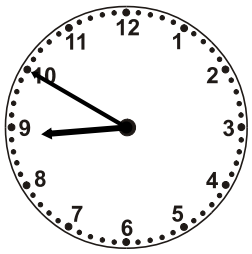

3.
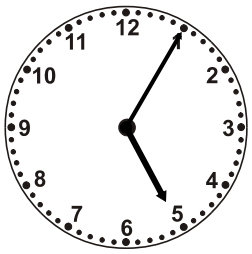

4.
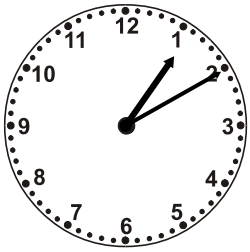

5.
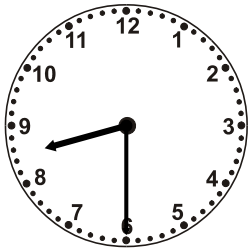

6.
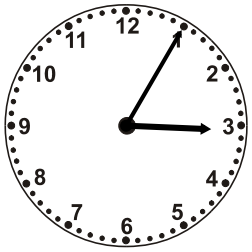

7.
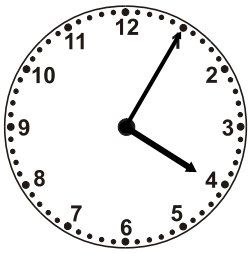

8.
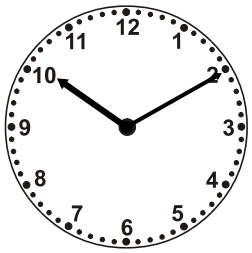

9.
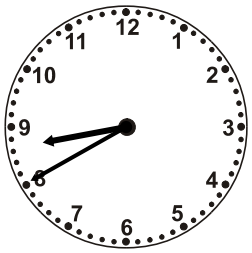

10.
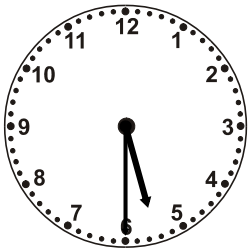

11.
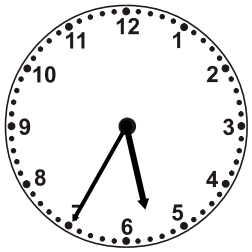

12.
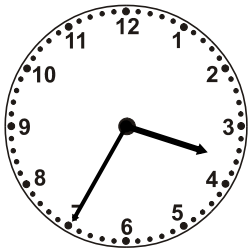

Answers

time

Show the time for each clock.

1. 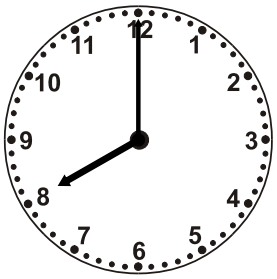

8:00

2. 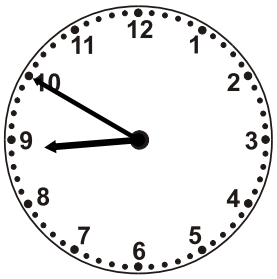

8:50

3. 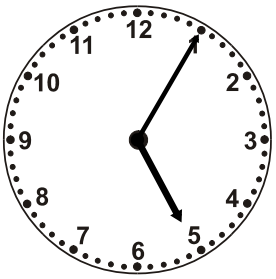

5:05

4. 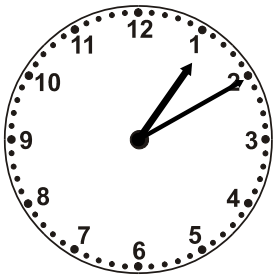

1:10

5. 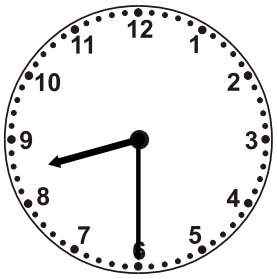

8:30

6. 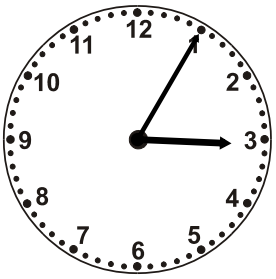

3:05

7. 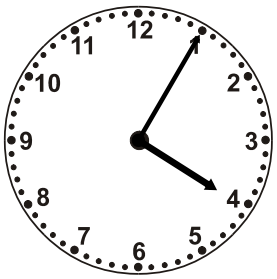

4:05

8. 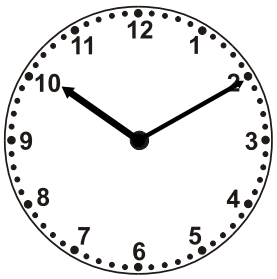

10:10

9. 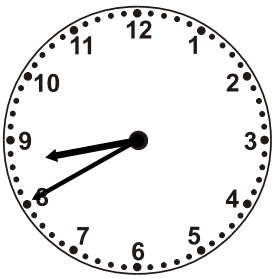

8:40

10. 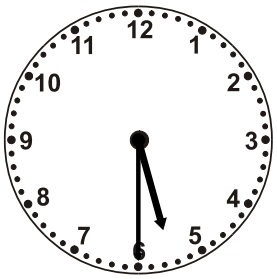

5:30

11. 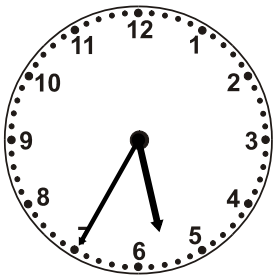

5:35

12. 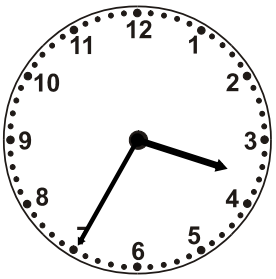

3:35